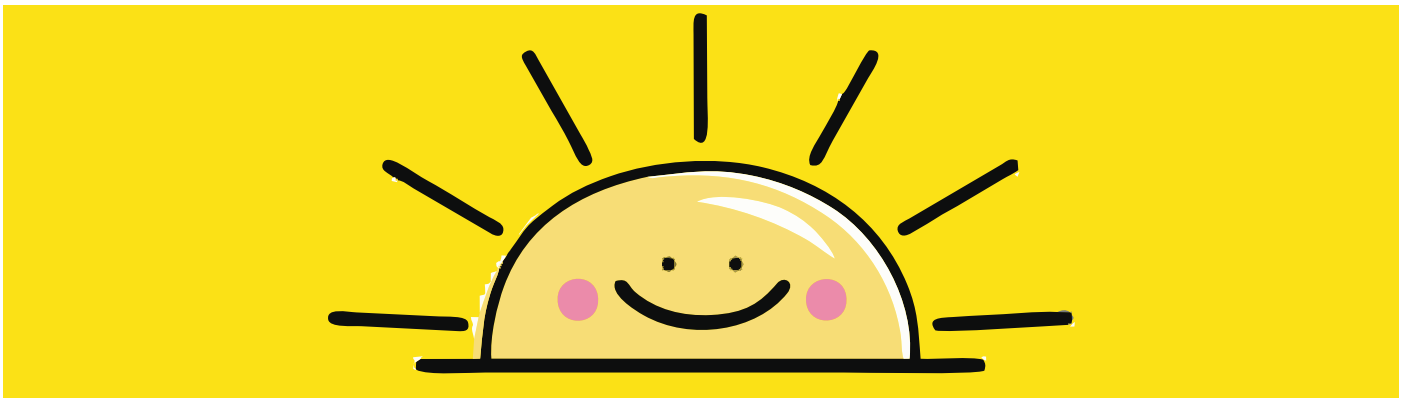

Mit morgenhæfte 1E

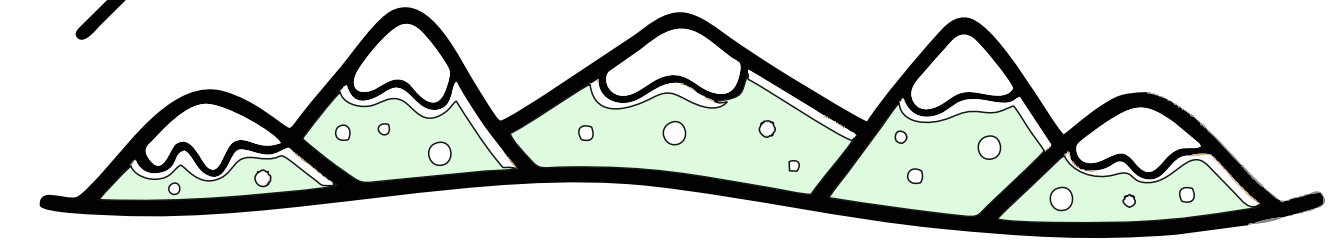

dansk matematik engelsk billedkunst

Navn og klasse:

2023 © dansktip.dk

Må benyttes efter gældende aftale med Copydan.

Dansk

Skriv det lille bogstav ved de store bogstaver.

B E L H

F J I C

A K D G

Dansk

Find vej gennem labyrinten ved kun at gå på VOKALER.

a	e	i	o	m	n	k	l	p	t	r	w
t	m	h	u	v	b	ø	e	u	i	s	q
r	q	a	y	r	l	å	k	h	y	f	g
n	b	ø	v	d	s	a	f	g	ø	j	h
w	m	å	i	e	y	o	j	k	y	k	l
g	h	j	l	k	r	t	p	l	a	i	e
f	d	s	z	x	c	w	v	b	n	m	å

2023 © dansktip.dk

Må benyttes efter gældende aftale med Copydan.

Engelsk

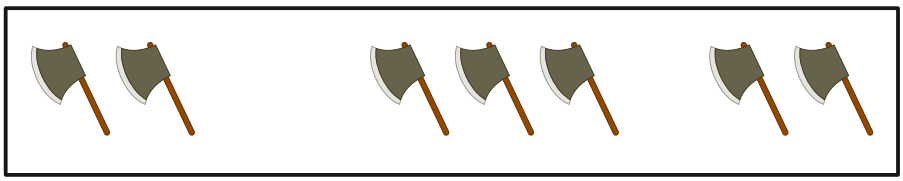

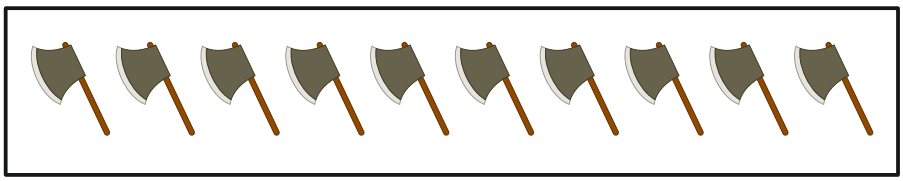

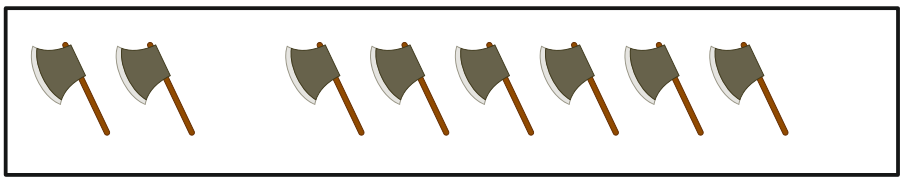

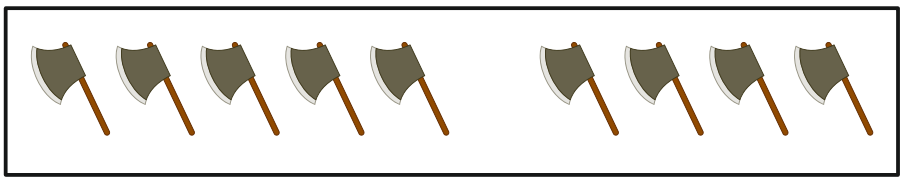

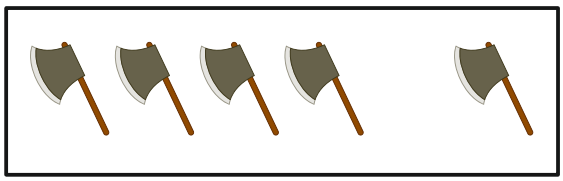

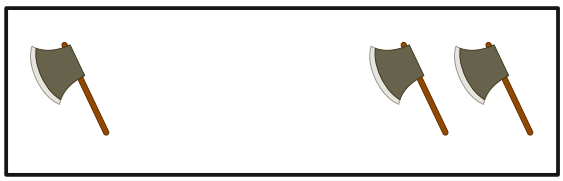

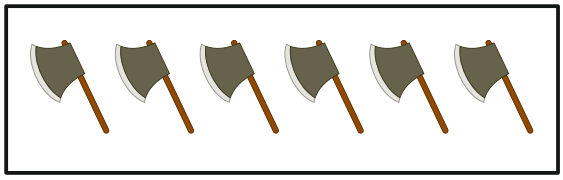

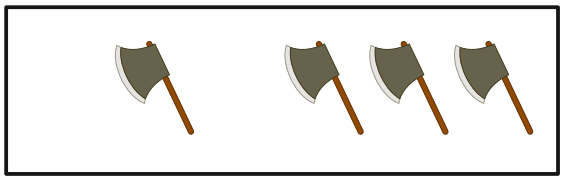

Hvor mange? Skriv tallet på engelsk.

1 one
2 two
3 three
4 four
5 five
6 six
7 seven
8 eight
9 nine
10 ten

2023 © dansktip.dk

Må benyttes efter gældende aftale med Copydan.

Matematik

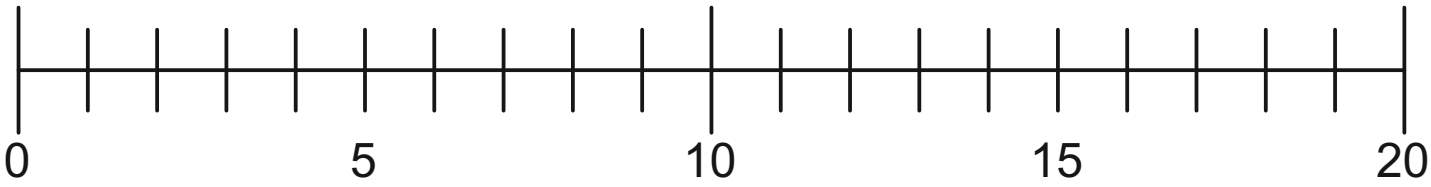

Sæt streg fra tallet til det rigtige sted på tallinjen.

1 6 9 14 17 16

4 2 8 11 13 19

Matematik

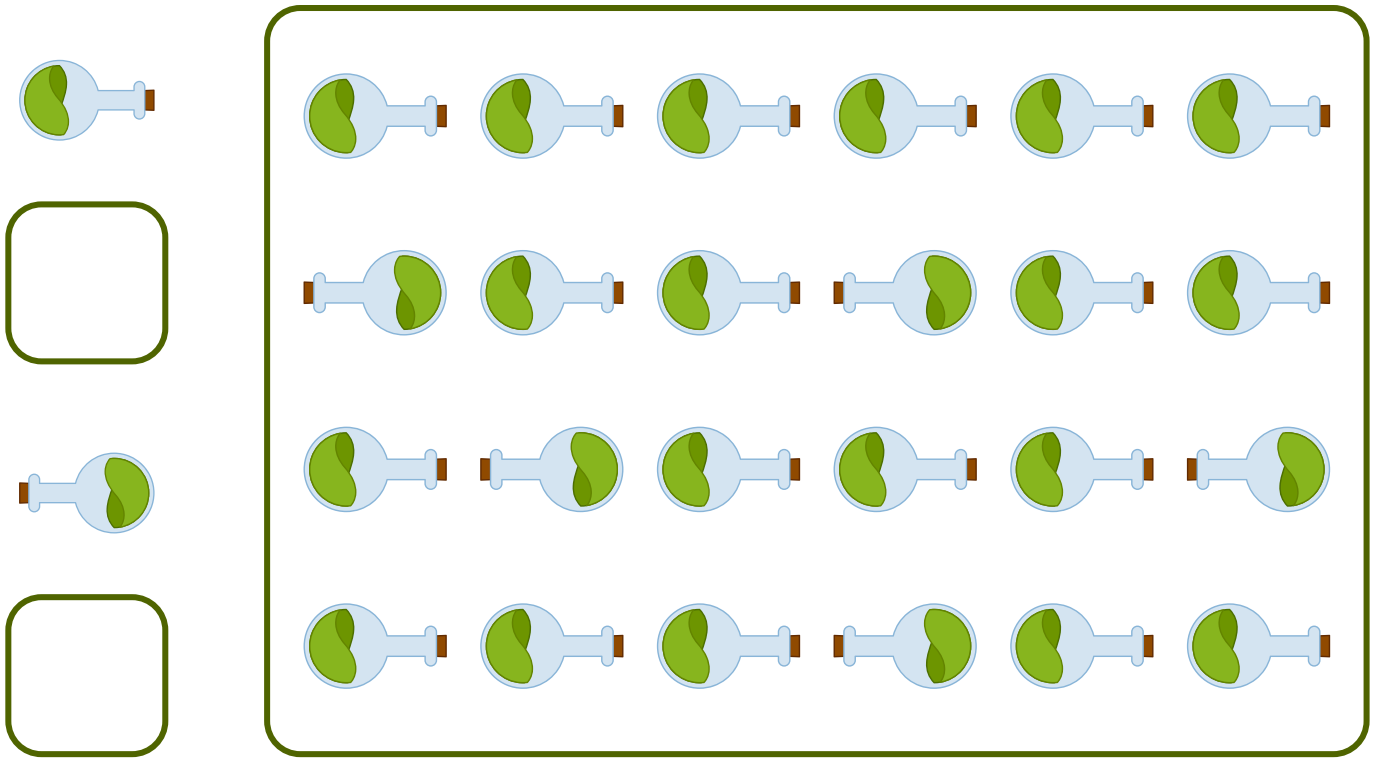

Tæl. Hvor mange i hver retning?

2023 © dansktip.dk

Må benyttes efter gældende aftale med Copydan.

Billedkunst

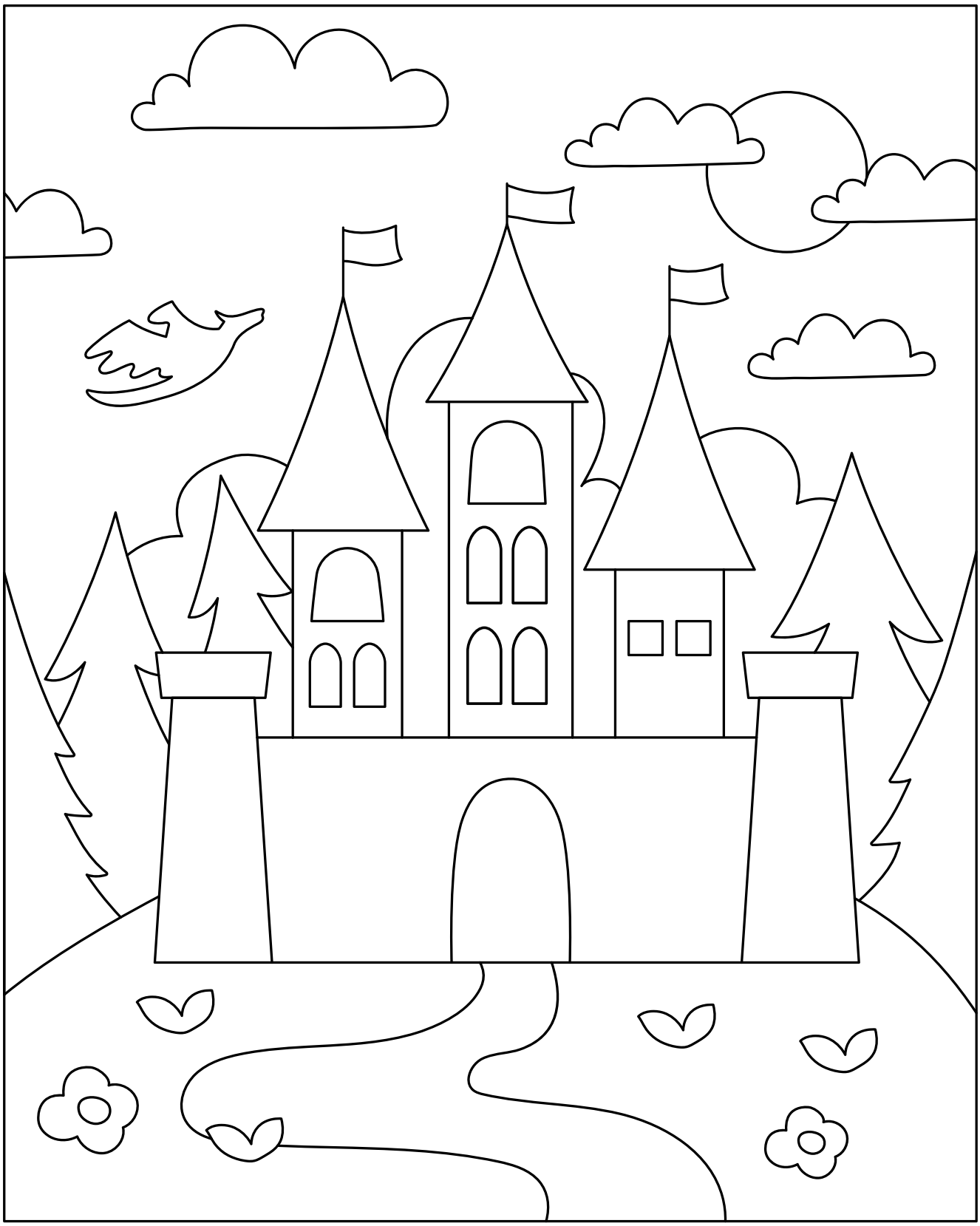

Farv tegningen af borgen.

2023 © dansktip.dk

Må benyttes efter gældende aftale med Copydan.

Dansk

Læs og match. Sæt streg mellem kasserne, så der dannes en sætning.

En myre bor i en ...	*lang grå snabel og nogle store ører.*
En elefant har en ...	*hund i en snor.*
En kat siger miav, og ...	*myretur med de andre myrer.*
Mia går tur med sin ...	*græs og drikker vand.*
Lasses kat har lige ...	*en hund siger vov.*
I går blev Frida ...	*stukket af en bi på sin arm.*
En ko spiser ...	*født katte-killinger.*

2023 © dansktip.dk

Må benyttes efter gældende aftale med Copydan.

Matematik

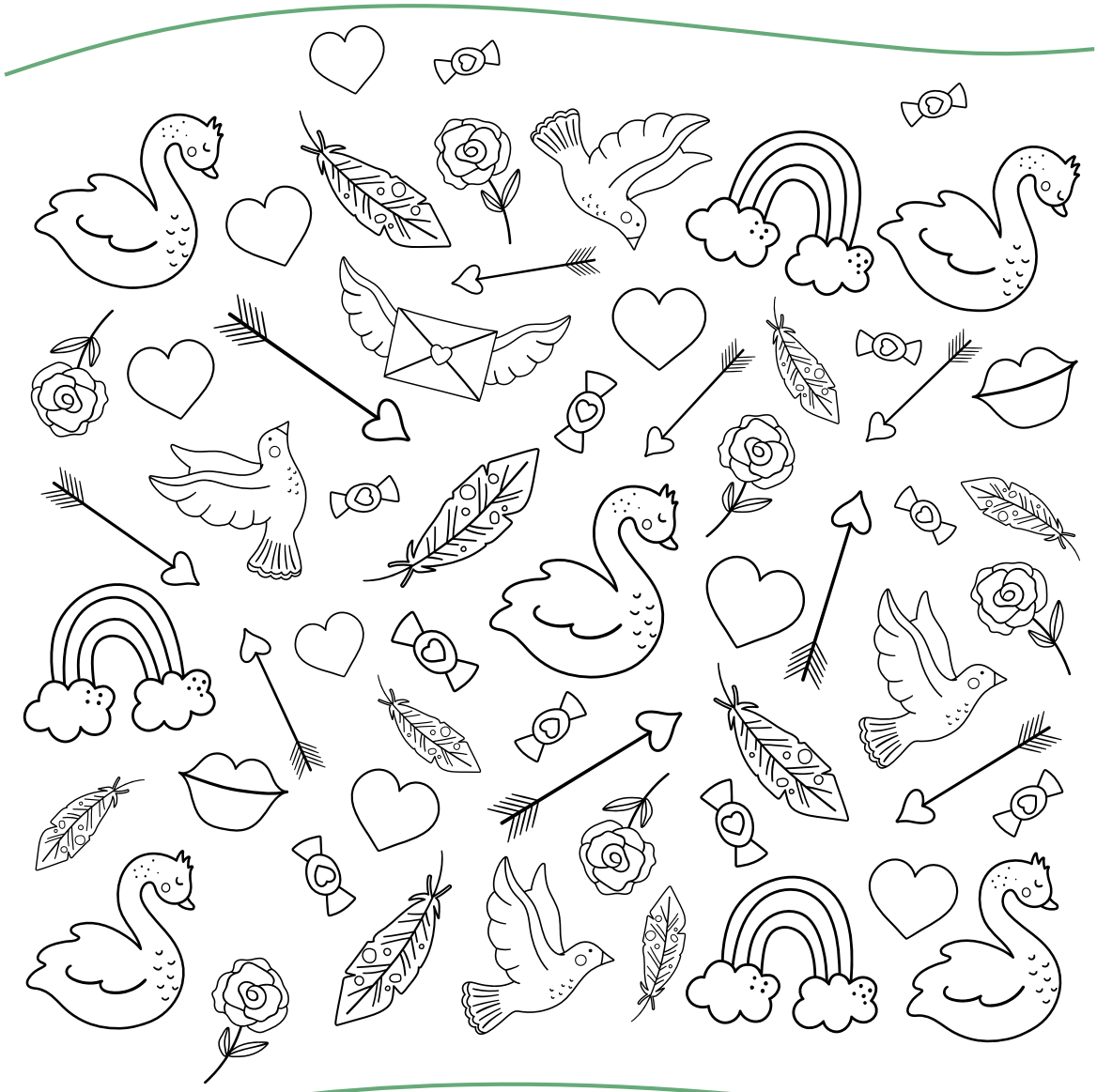

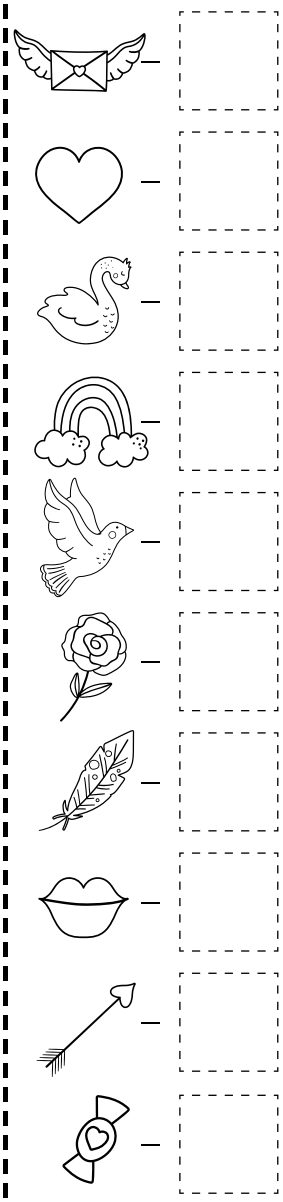

Tæl. Hvor mange af hver slags?

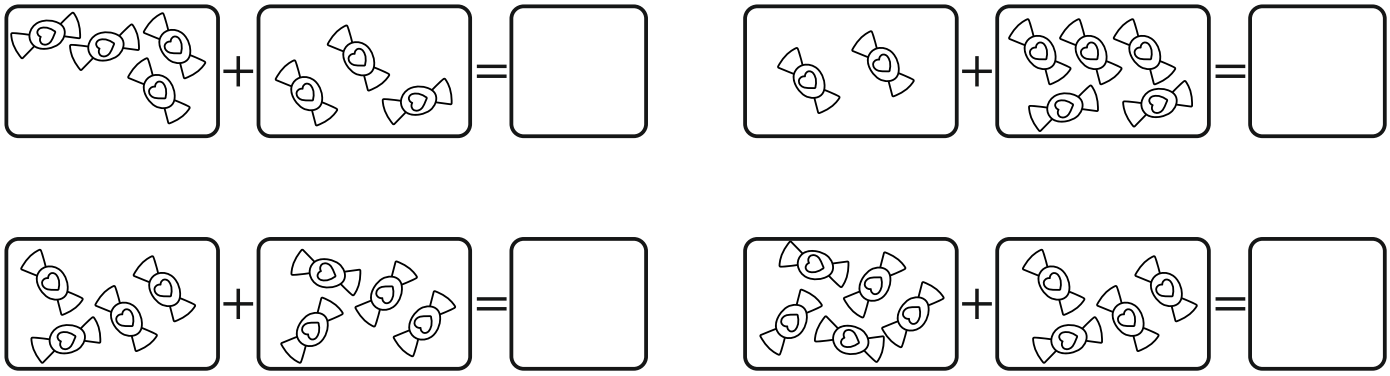

Plus med karameller:

2023 © dansktip.dk

Må benyttes efter gældende aftale med Copydan.

Dansk

Skriv det lille bogstav ved de store bogstaver.

N ☐ U ☐ T ☐ O ☐

Y ☐ M ☐ S ☐ P ☐

Æ ☐ Ø ☐ R ☐ Å ☐

Matematik

Regn plus-stykkerne.

19 + 2 = ☐ 18 + 6 = ☐

20 + 3 = ☐ 12 + 6 = ☐

11 + 7 = ☐ 14 + 4 = ☐

15 + 3 = ☐ 13 + 7 = ☐

2023 © dansktip.dk

Må benyttes efter gældende aftale med Copydan.

Billedkunst

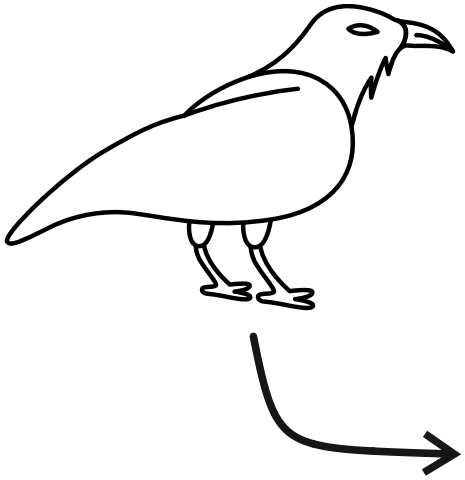

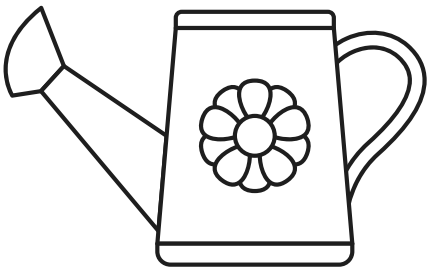

Tegn magen til.

2023 © dansktip.dk

Må benyttes efter gældende aftale med Copydan.

Matematik

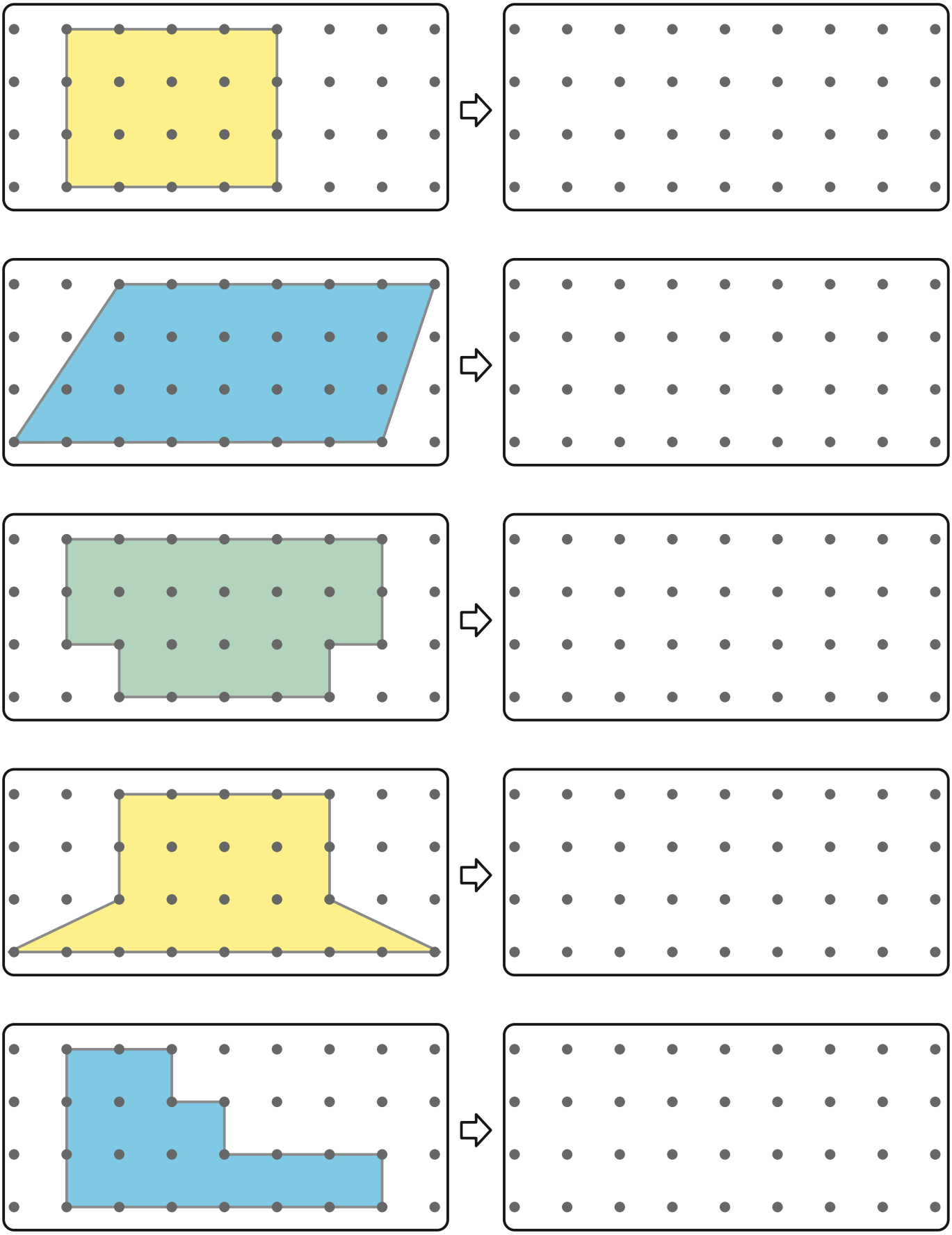

Tegn det samme.

2023 © dansktip.dk

Må benyttes efter gældende aftale med Copydan.

Dansk

Sæt streg mellem ord, der rimer, og skriv rim-parrene.

lus	hår		
lår	blå		
pil	mus		
grå	ged		
æg	smil		
fed	skæg		

Dansk

Skriv selv et ord, der rimer på ...

due

klo

fin

2023 © dansktip.dk

Må benyttes efter gældende aftale med Copydan.

Billedkunst

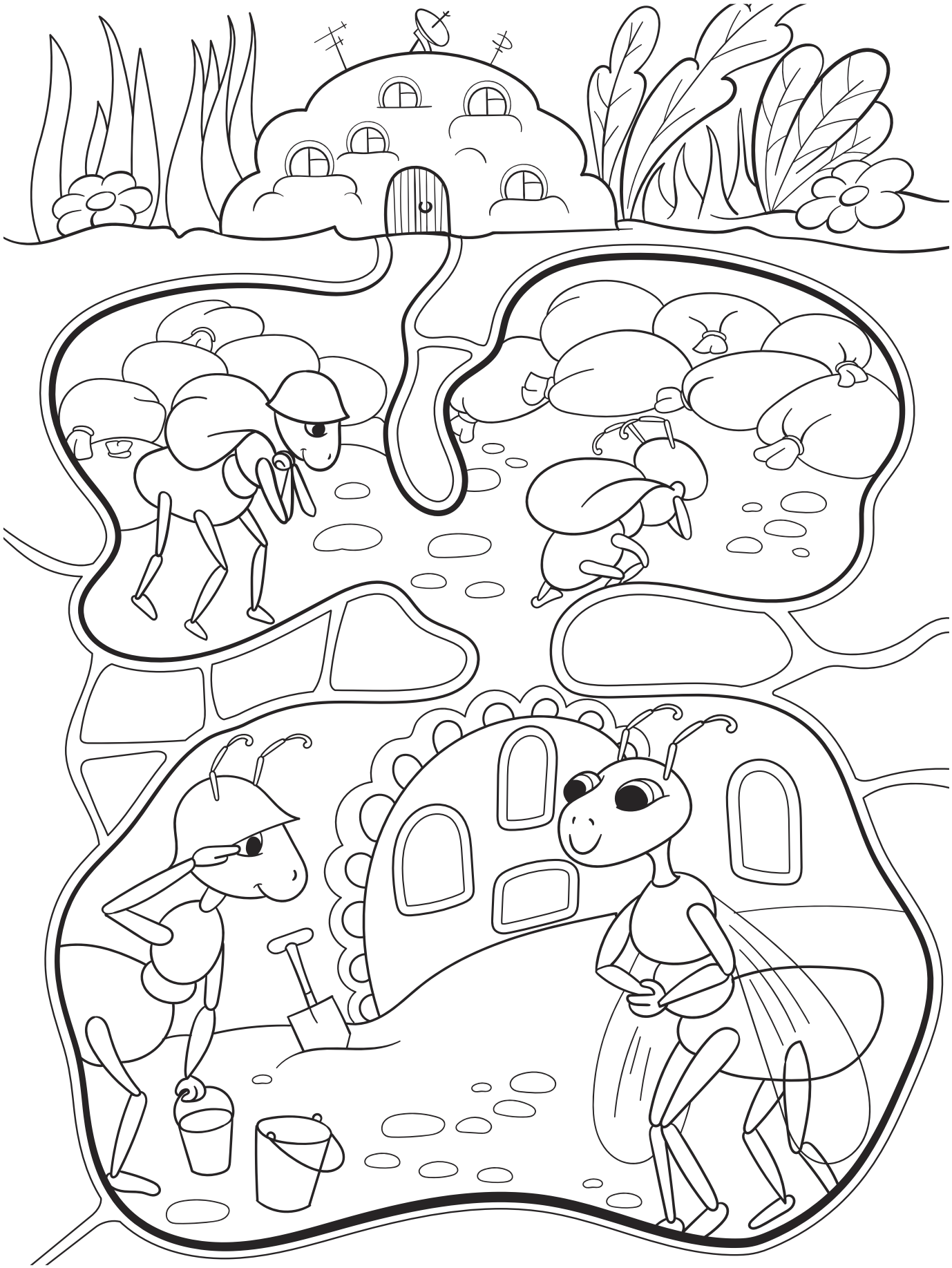

Farv tegningen af myreturen.

2023 © dansktip.dk

Må benyttes efter gældende aftale med Copydan.