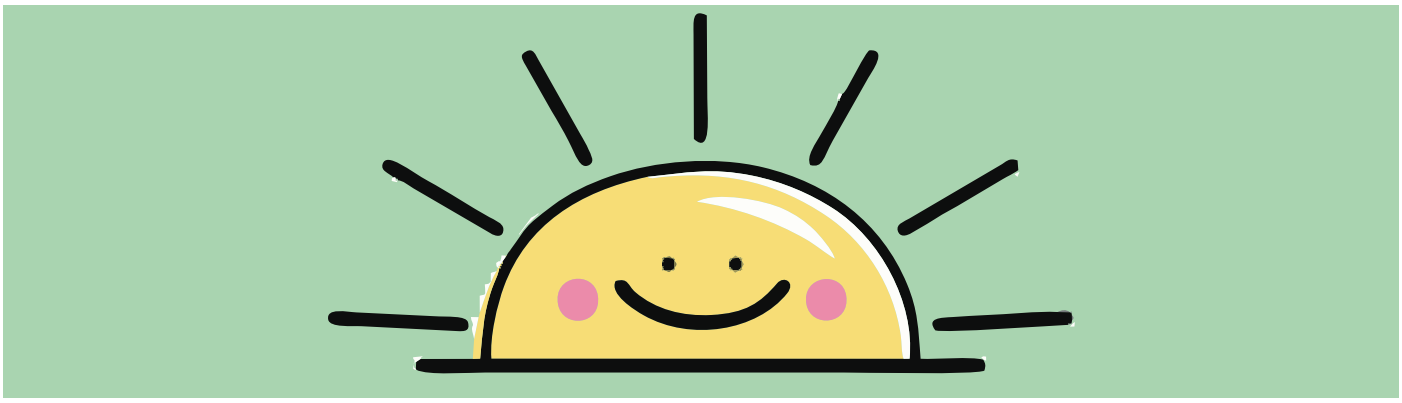

Mit morgenhæfte OB

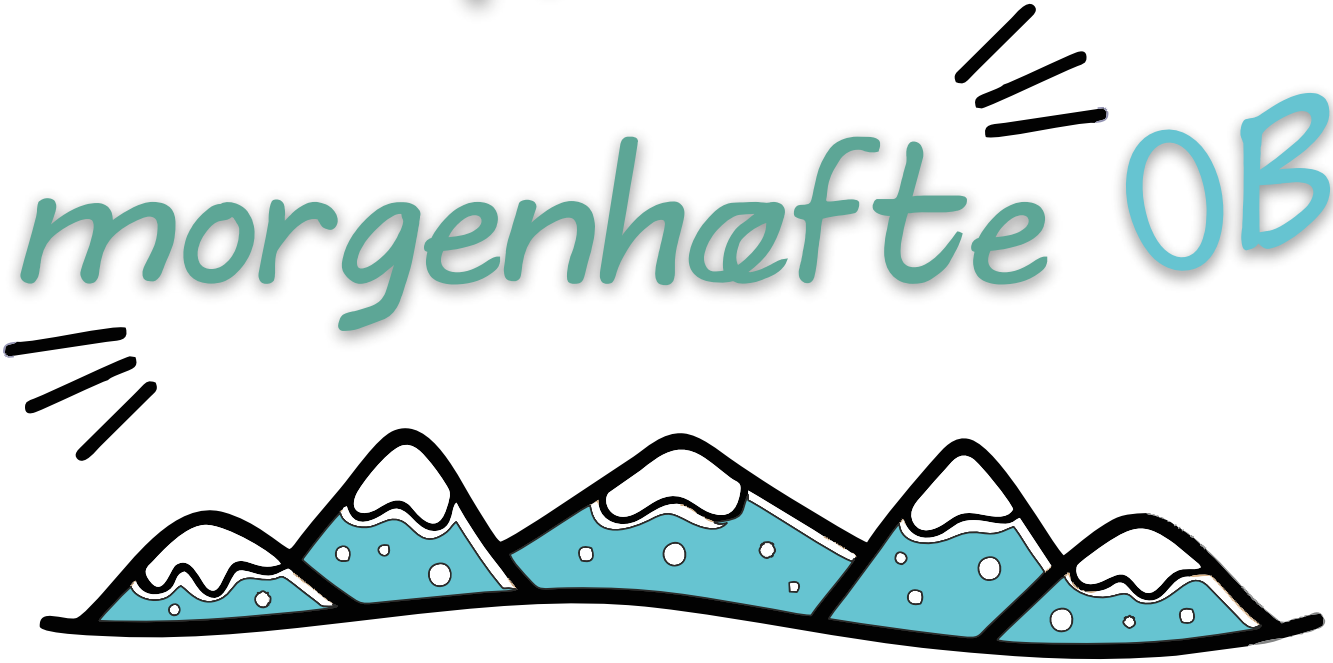

dansk matematik motorik farv

Navn og klasse:

2021 © dansktip.dk

Dansk

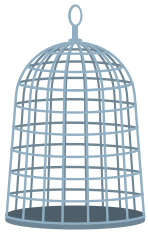

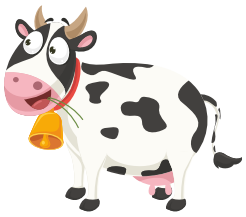

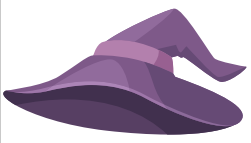

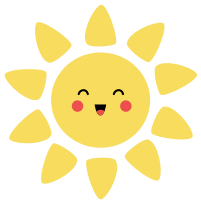

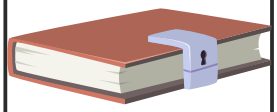

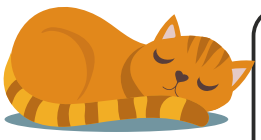

Hvad rimer? Skriv et ord, der rimer på billedet.

Matematik

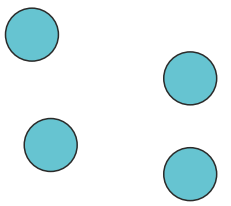

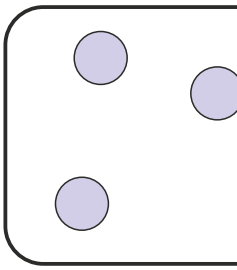

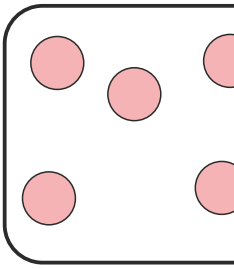

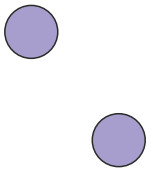

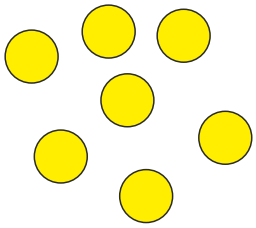

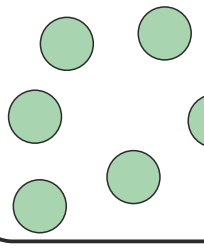

Tæl. Hvor mange bolde i hver kasse? Skriv tallet.

2021 © dansktip.dk

Farv

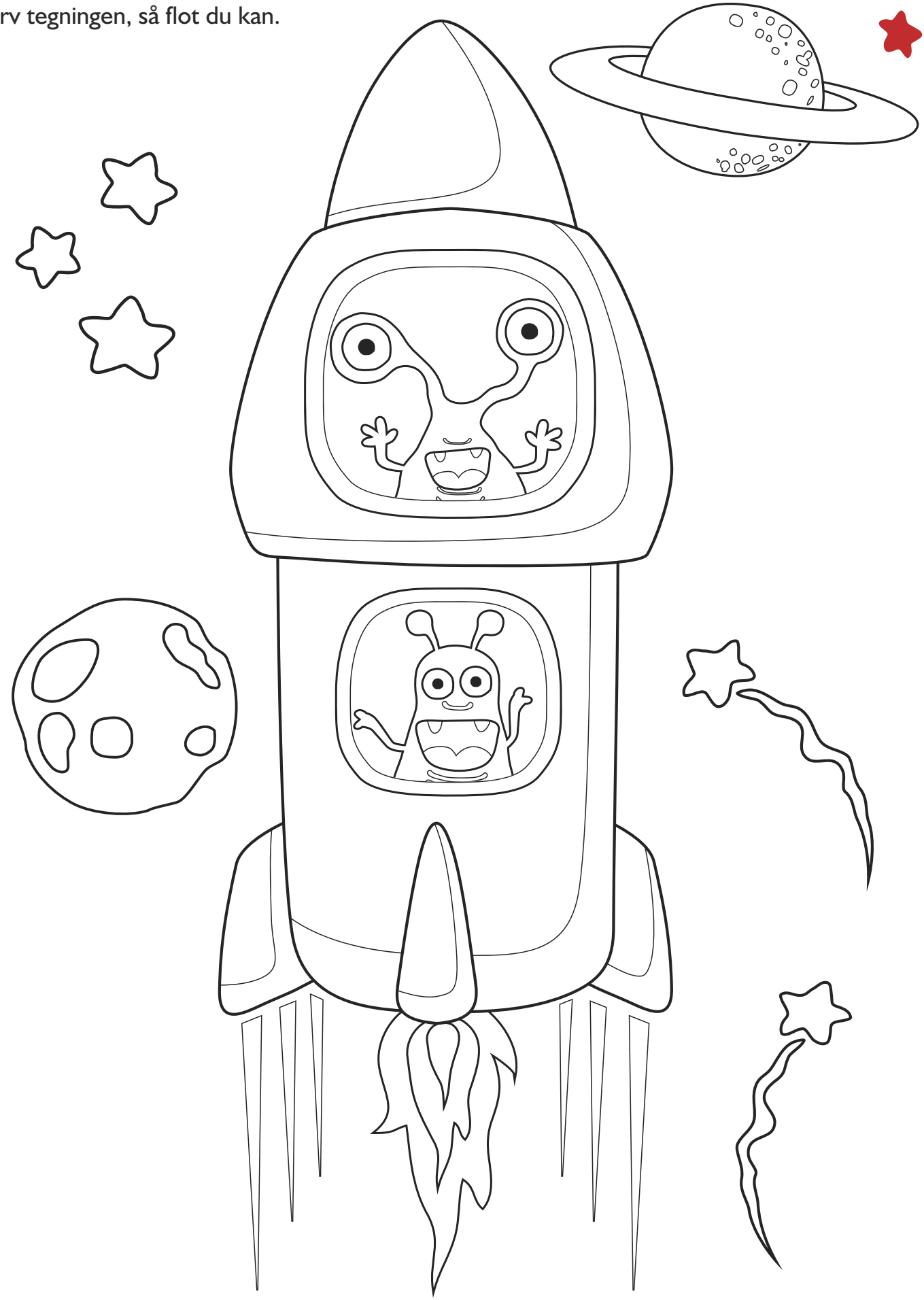

Farv tegningen, så flot du kan.

2021 © dansktip.dk

Motorik

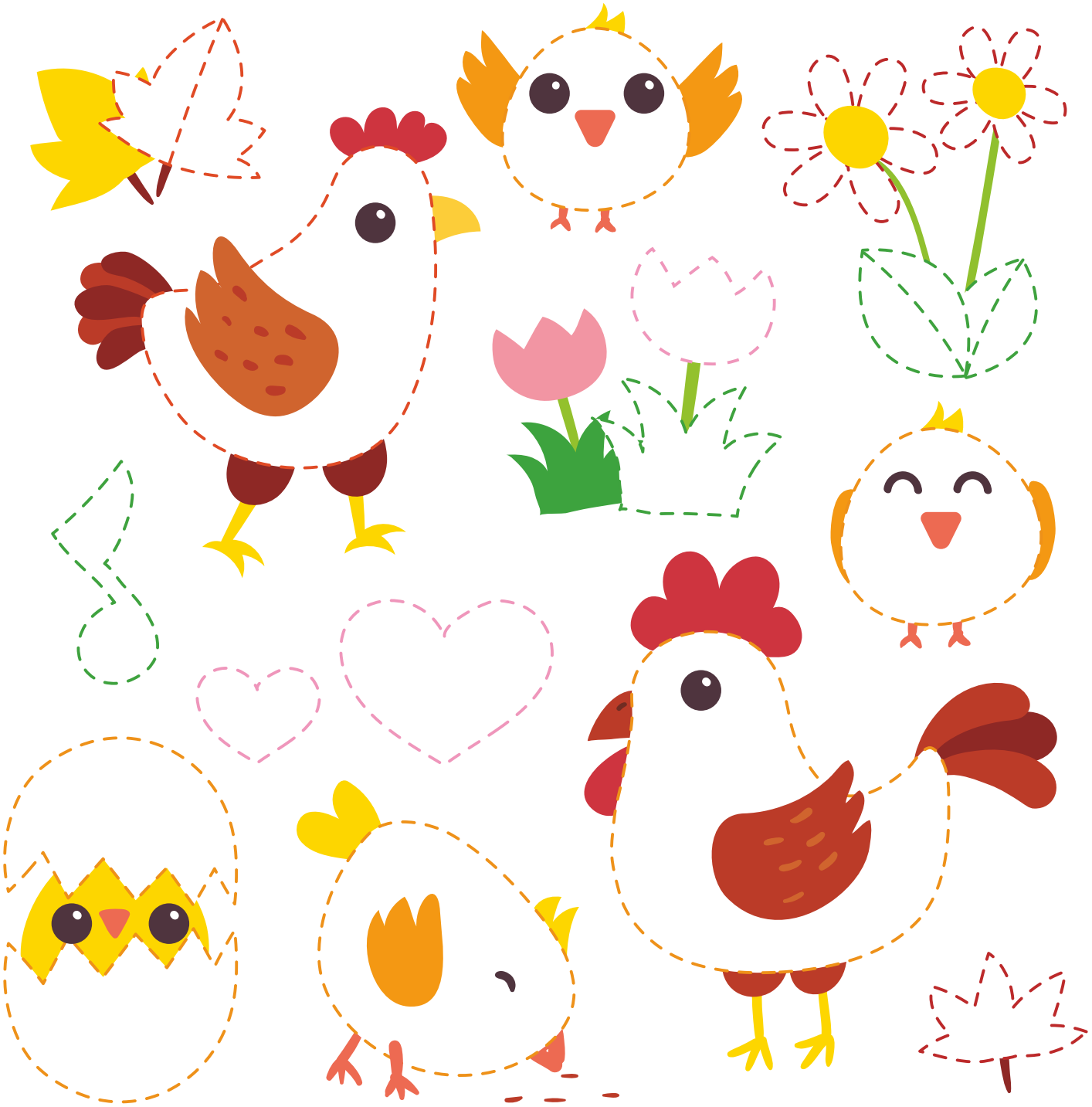

Tegn oveni alle de stiplede linjer med din blyant. Du må gerne farve til sidst.

2021 © dansktip.dk

Dansk

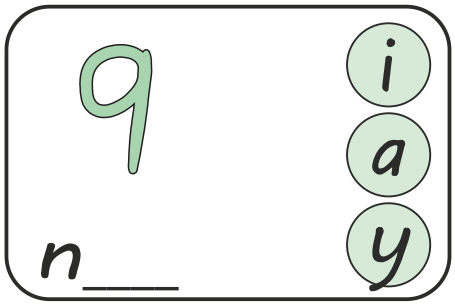

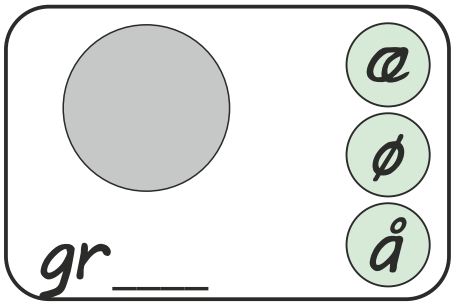

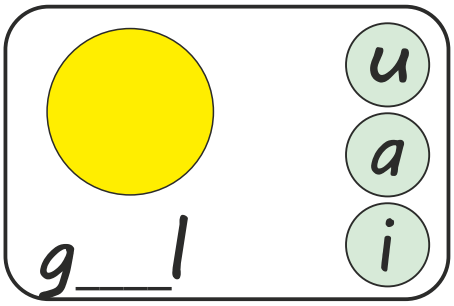

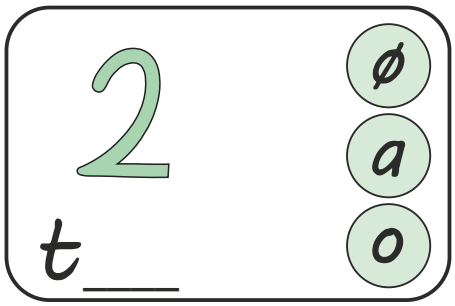

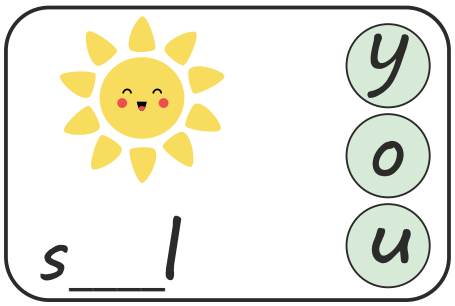

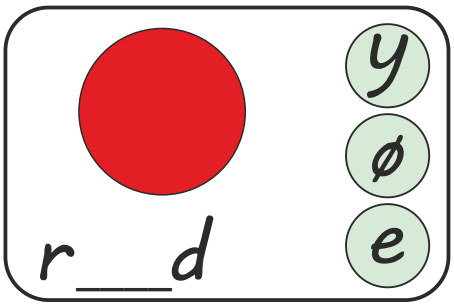

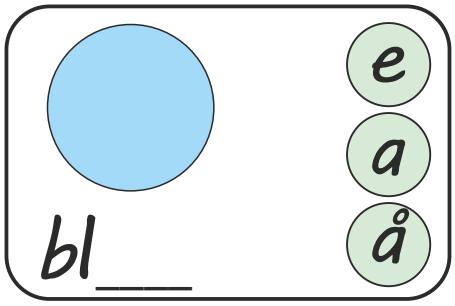

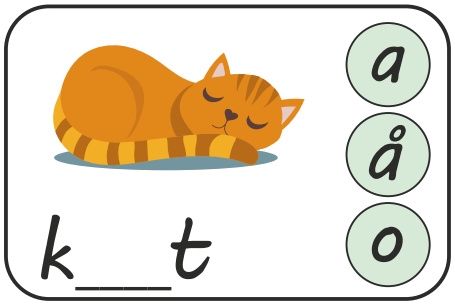

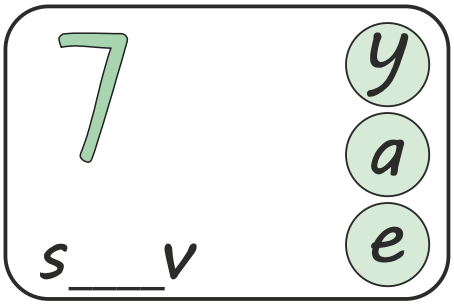

Indsæt den vokal, der mangler i hvert ord.

Matematik

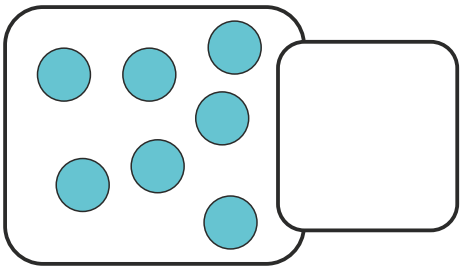

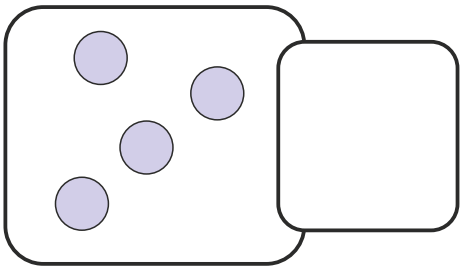

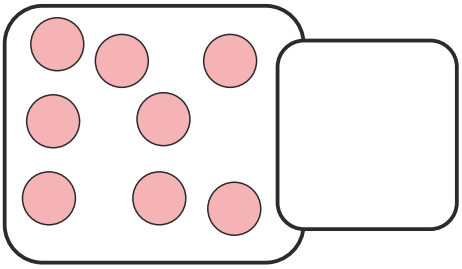

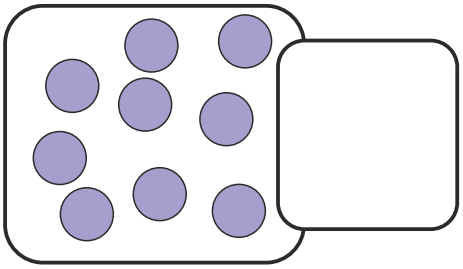

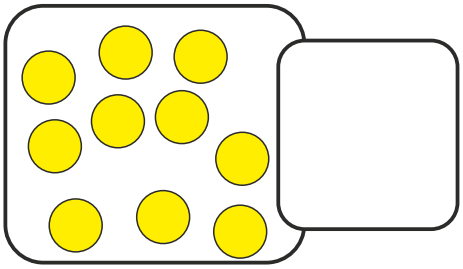

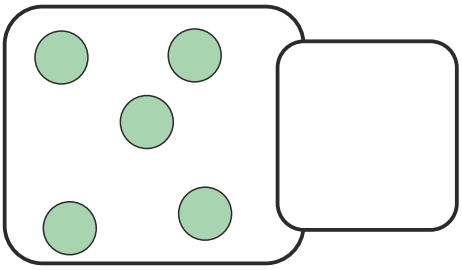

Tæl. Hvor mange bolde i hver kasse? Skriv tallet.

2021 © dansktip.dk

Motorik

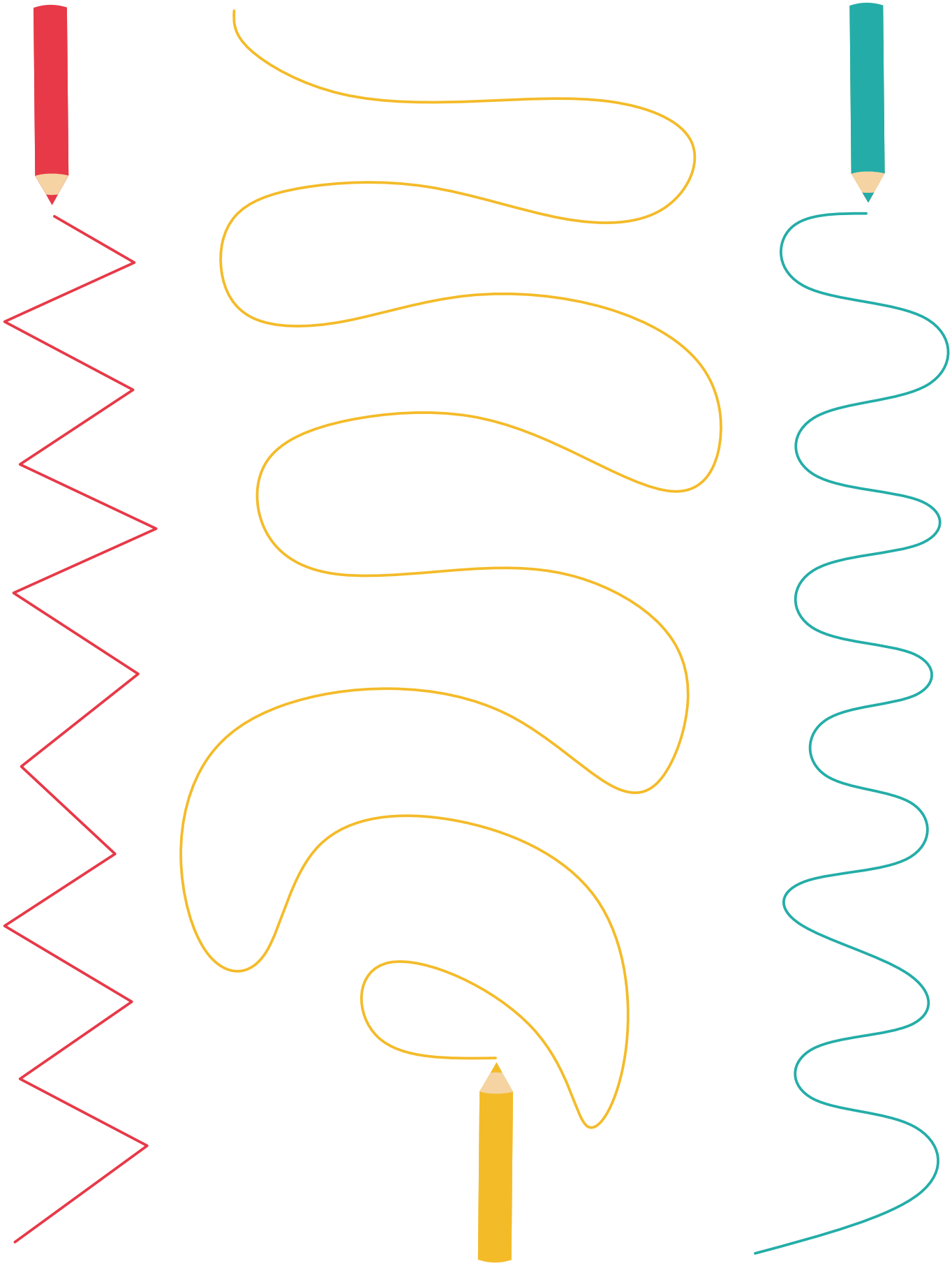

Følg blyantens streg med din blyant, så præcis du kan.

2021 © dansktip.dk

Dansk

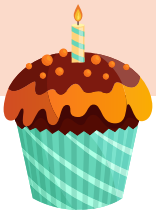

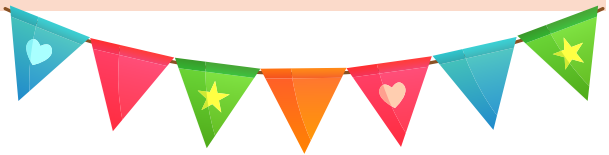

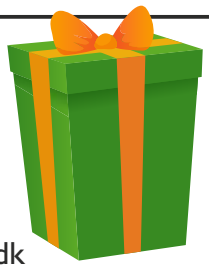

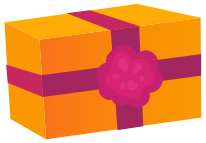

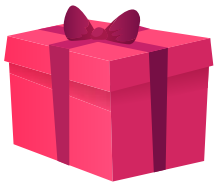

Skriv om din fødselsdag.
Du må gerne børnestave.

2021 © dansktip.dk

Farv

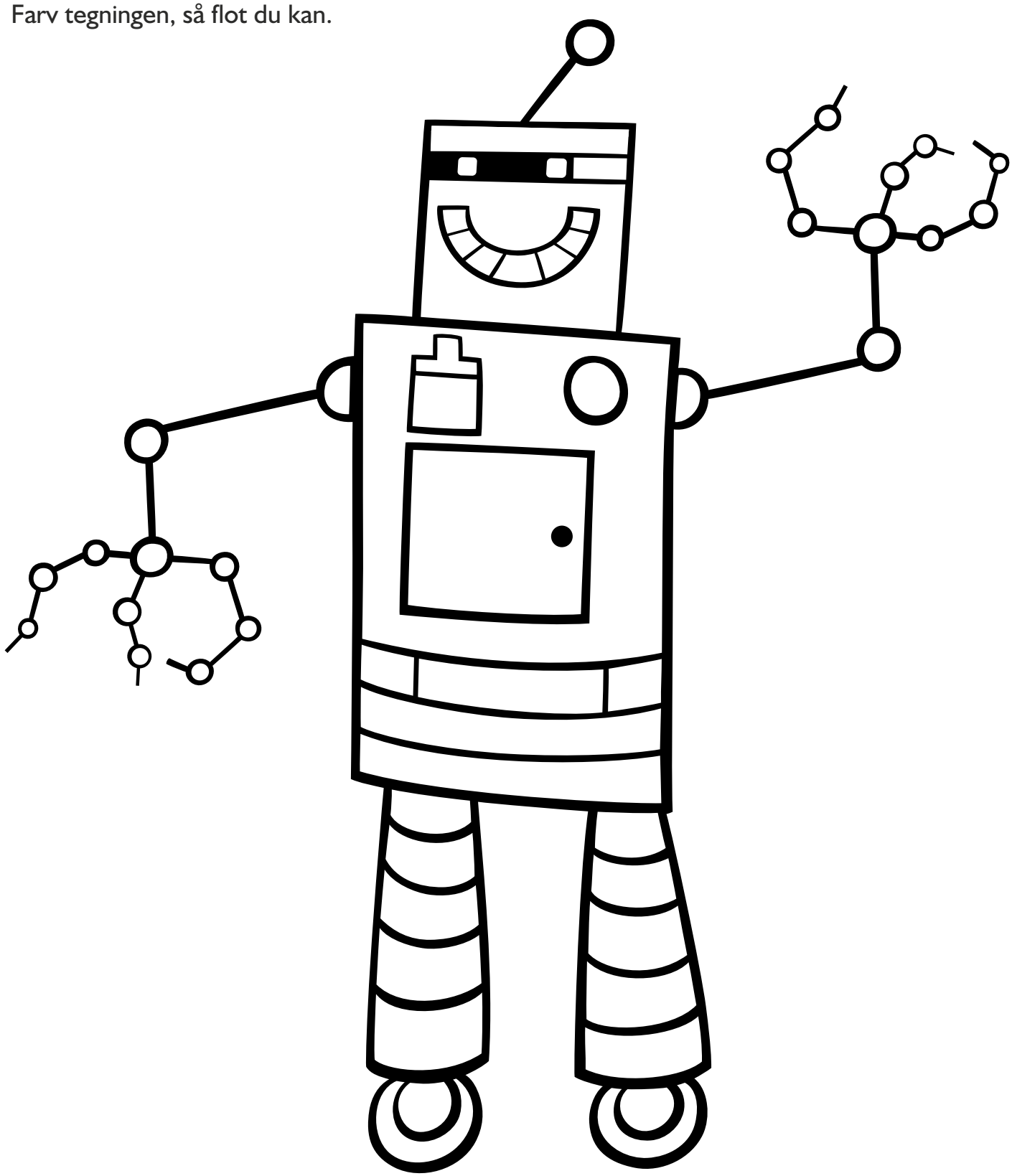

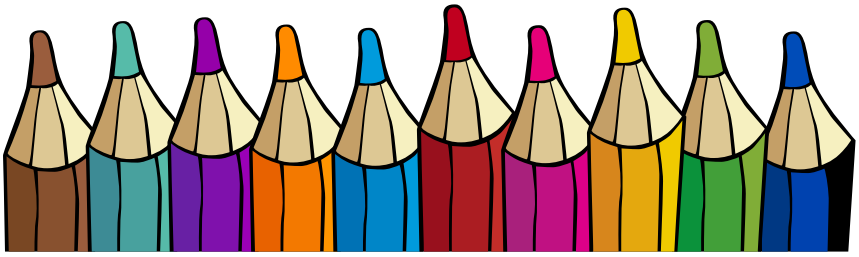

Farv tegningen, så flot du kan.

2021 © dansktip.dk

Matematik

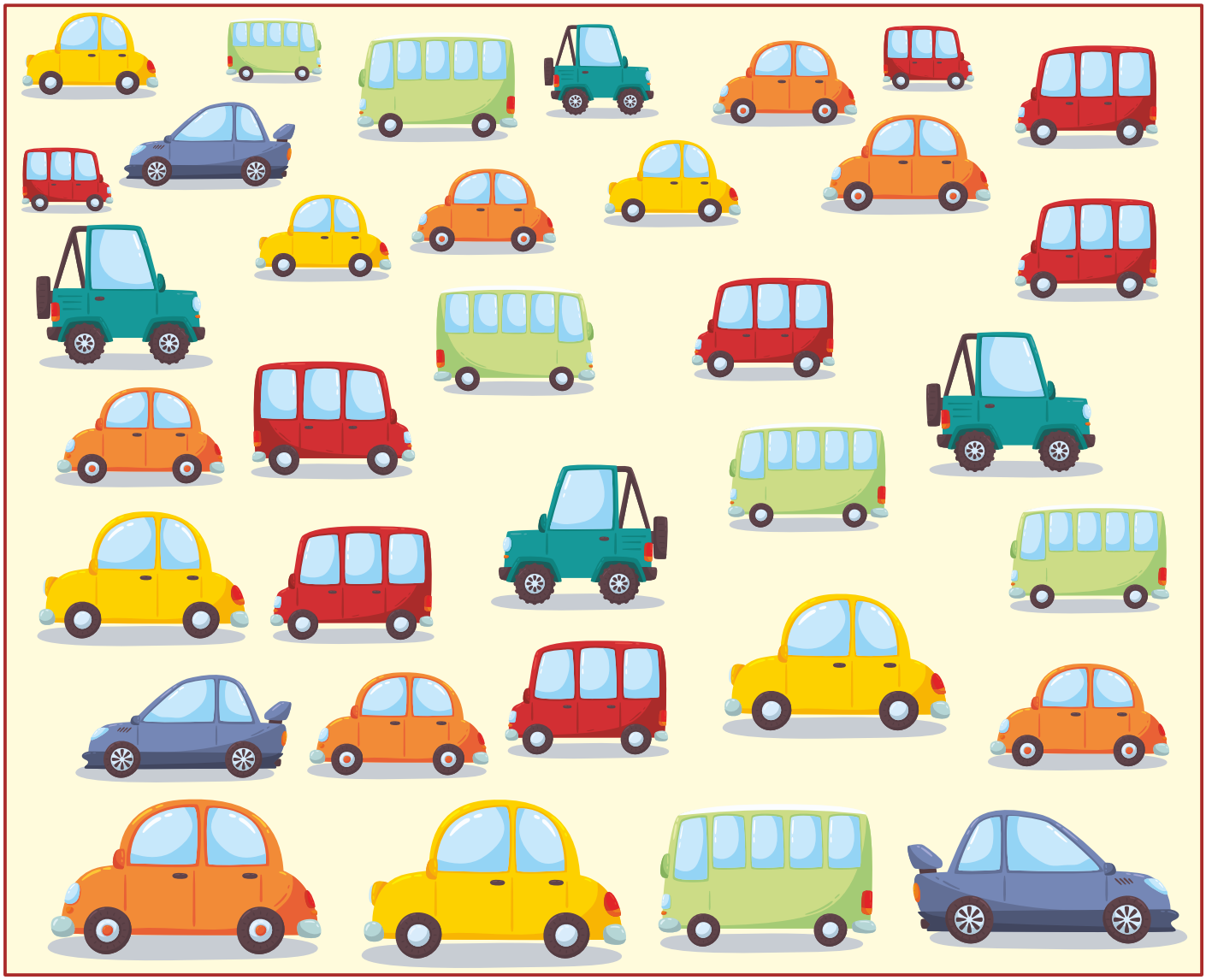

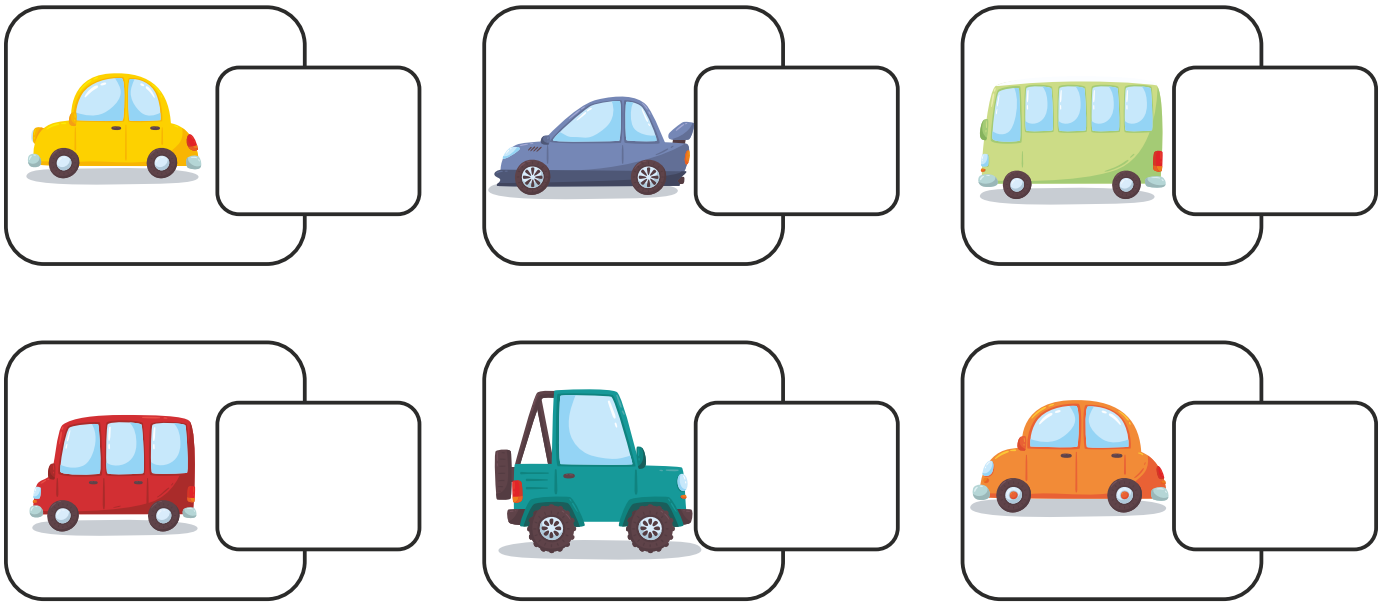

Tæl. Hvor mange af hver bil?

2021 © dansktip.dk

Dansk

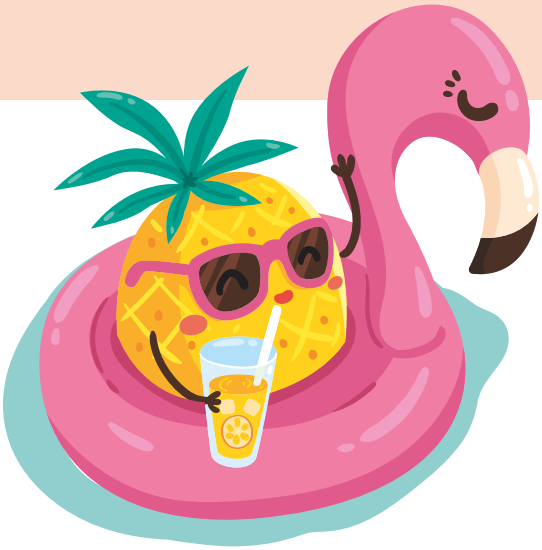

Skriv, hvad du godt kan lide ved «sommer».
Du må gerne børnestave.

2021 © dansktip.dk

Matematik

Regn plus-stykkerne.

2 + 3 =	____	4 + 4 =	____	3 + 2 =	____
2 + 5 =	____	4 + 6 =	____	3 + 4 =	____
2 + 7 =	____	4 + 8 =	____	3 + 6 =	____

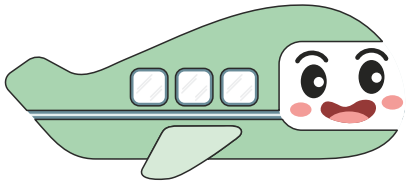

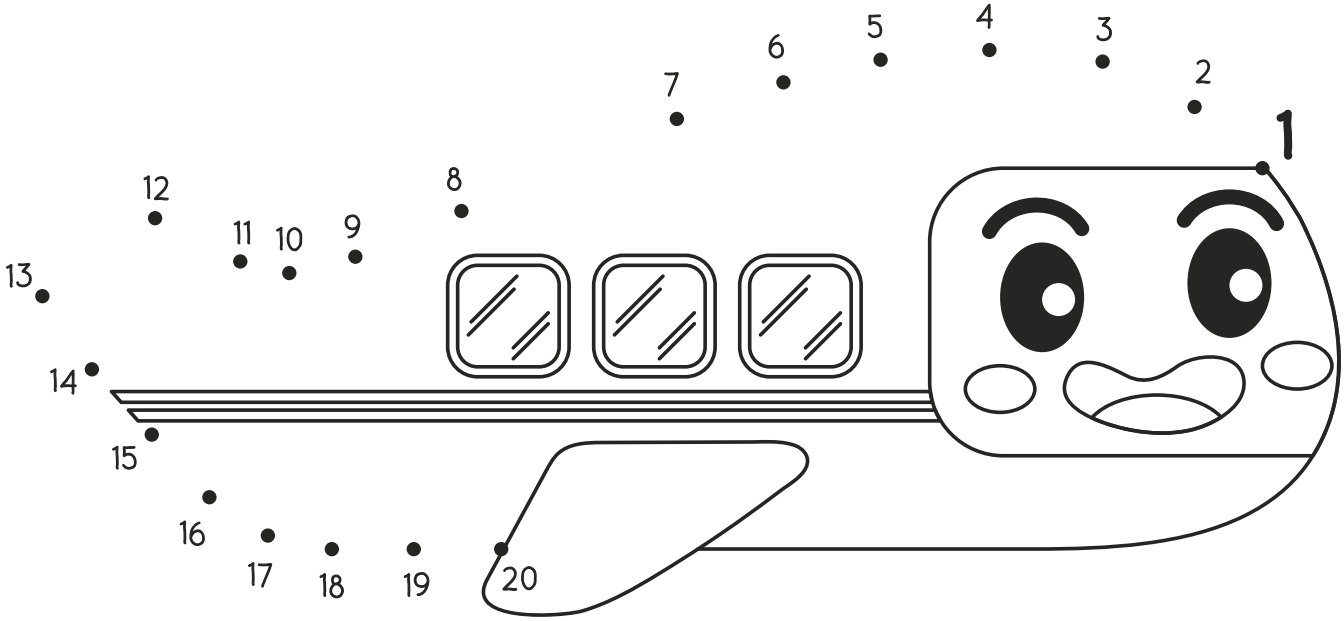

Sæt streg fra prik til prik. Start ved 1-tallet og slut ved 20. Farv til sidst.

2021 © dansktip.dk

Motorik

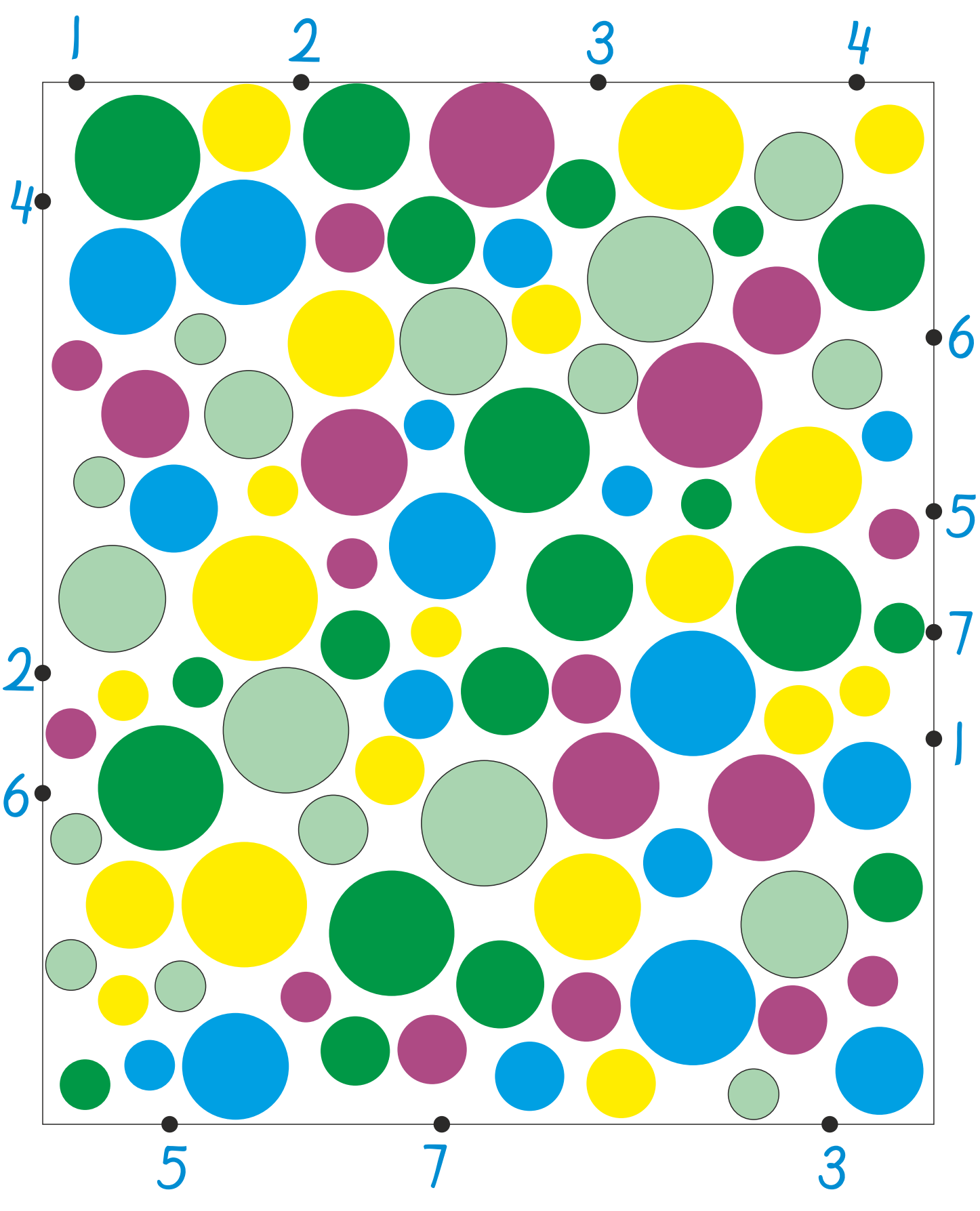

Sæt streg mellem ens tal. Du må ikke røre cirklerne!

2021 © dansktip.dk